LASKE NÄMÄ TEHTÄVÄT. KUINKA MONTA YHTEENSÄ?

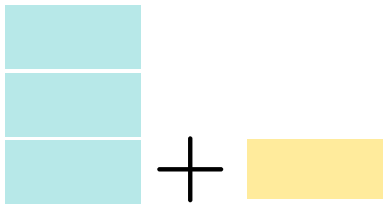

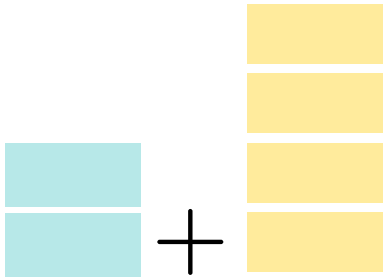

3 + 1

=

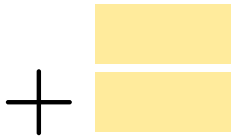

2 + 4

=

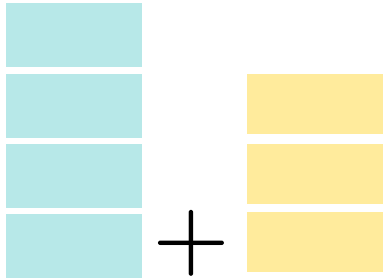

0 + 2

=

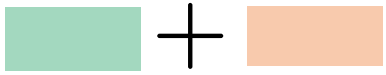

4 + 3

=

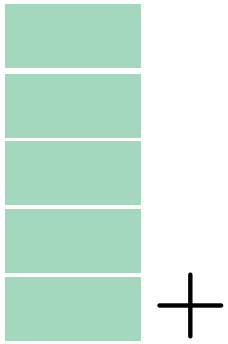

+

+

=

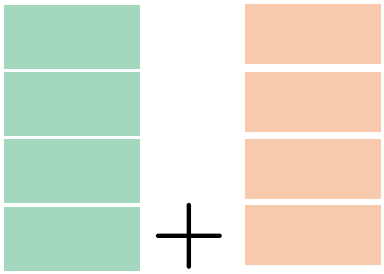

+

+

=

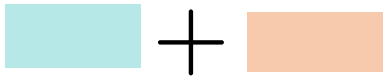

+

+

=

+

+

=